Name _____

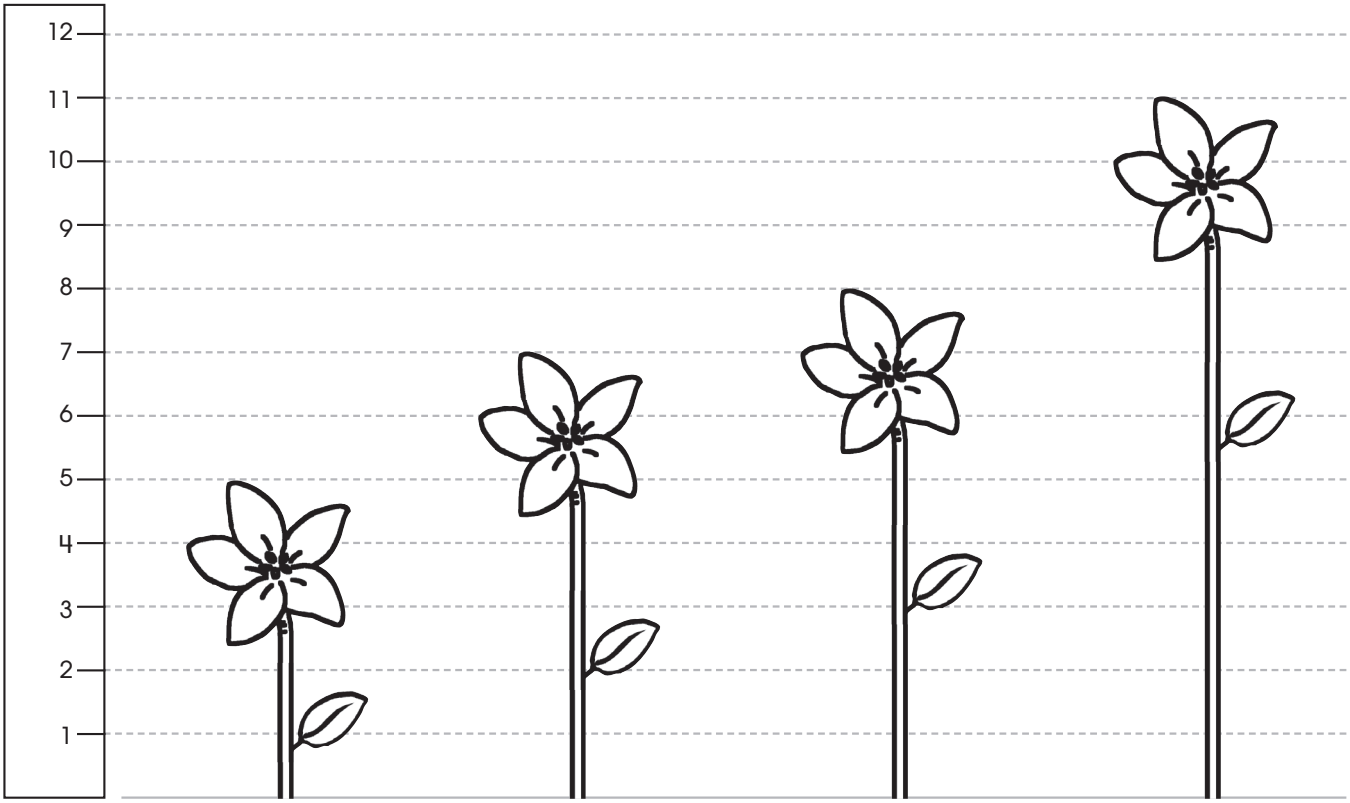

How many inches tall is each flower?

_____ inches _____ inches _____ inches _____ inches

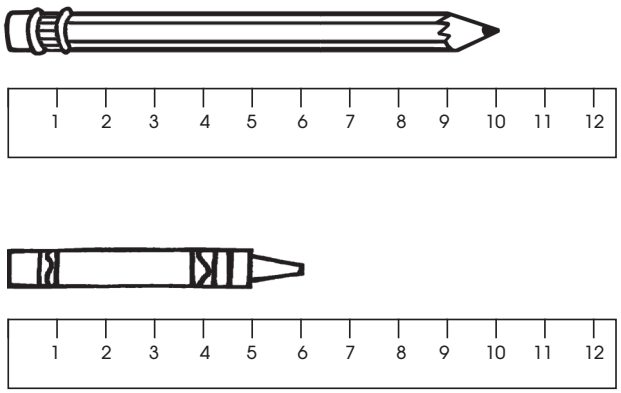

Do More!

How much **longer** is the pencil? Fill in and solve the problem.

= _____ inches

= _____ inches

_____ inches

– _____ inches

_____ inches longer

 Colossal Collection: Mathematics © Newmark Learning, LLC