Name _____

Write the time that is on each clock.

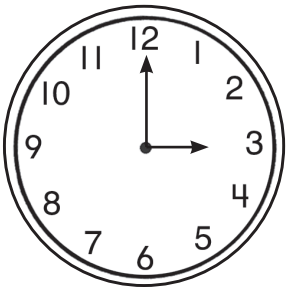

_____ : _____

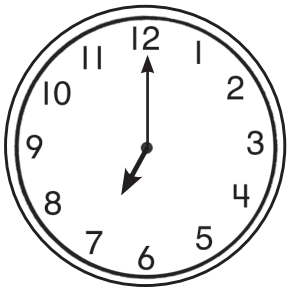

_____ : _____

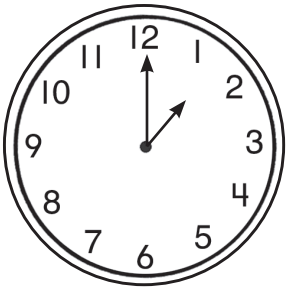

_____ : _____

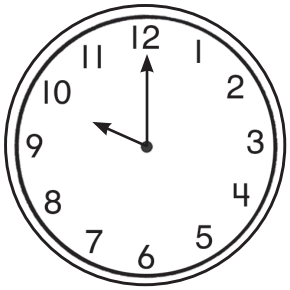

_____ : _____

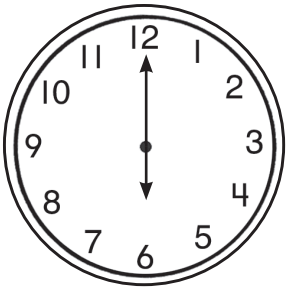

_____ : _____

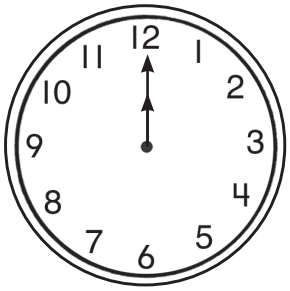

_____ : _____

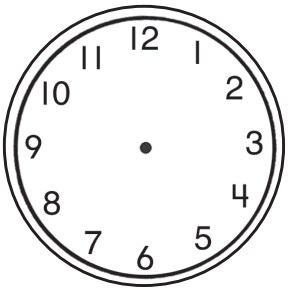

Draw hands on each clock to show the time.

4:00

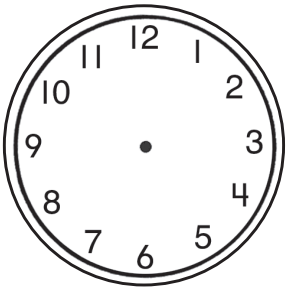

11:00

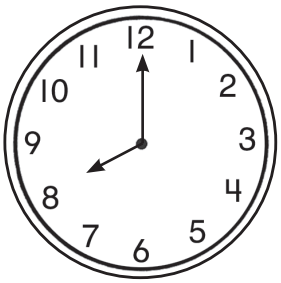

Do More! Nell ate breakfast at 8:00.

She had lunch 4 hours later. What time was lunch?

_____ : _____